OCR
Oxford Cambridge and RSA

Tuesday 9 June 2015 – Morning

A2 GCE CLASSICS: CLASSICAL CIVILISATION

F388/01 Art and Architecture in the Greek World

Candidates answer on the Answer Booklet.

OCR supplied materials:
- 12-page Answer Booklet (sent with general stationery)

Other materials required:
None

Duration: 2 hours

INSTRUCTIONS TO CANDIDATES

- Complete the boxes on the Answer Booklet with your name, centre number and candidate number.
- Use black ink. HB pencil may be used for graphs and diagrams only.
- Answer **one** question from Section A and **one** question from Section B.
- Read each question carefully. Make sure you know what you have to do before starting your answer.
- Start your answer to each question on a new page.
- Write the number of each question answered in the margin.
- Do **not** write in the bar codes.

INFORMATION FOR CANDIDATES

- The number of marks is given in brackets **[ ]** at the end of each question or part question.
- In this paper you are encouraged to use diagrams, sketches, etc., where appropriate, to illustrate your answers.
- The total number of marks for this paper is **100**.
- This document consists of **8** pages. Any blank pages are indicated.

INSTRUCTION TO EXAMS OFFICER / INVIGILATOR

- Do not send this Question Paper for marking; it should be retained in the centre or recycled. Please contact OCR Copyright should you wish to re-use this document.

© OCR 2015 [H/500/8453]
DC (NF/SW) 109279/3
OCR is an exempt Charity

Answer **one** question from Section A and **one** from Section B.

SECTION A – Commentary questions

Answer **either** Question 1 **or** Question 2.

Marks are awarded for the quality of written communication in your answer.

1

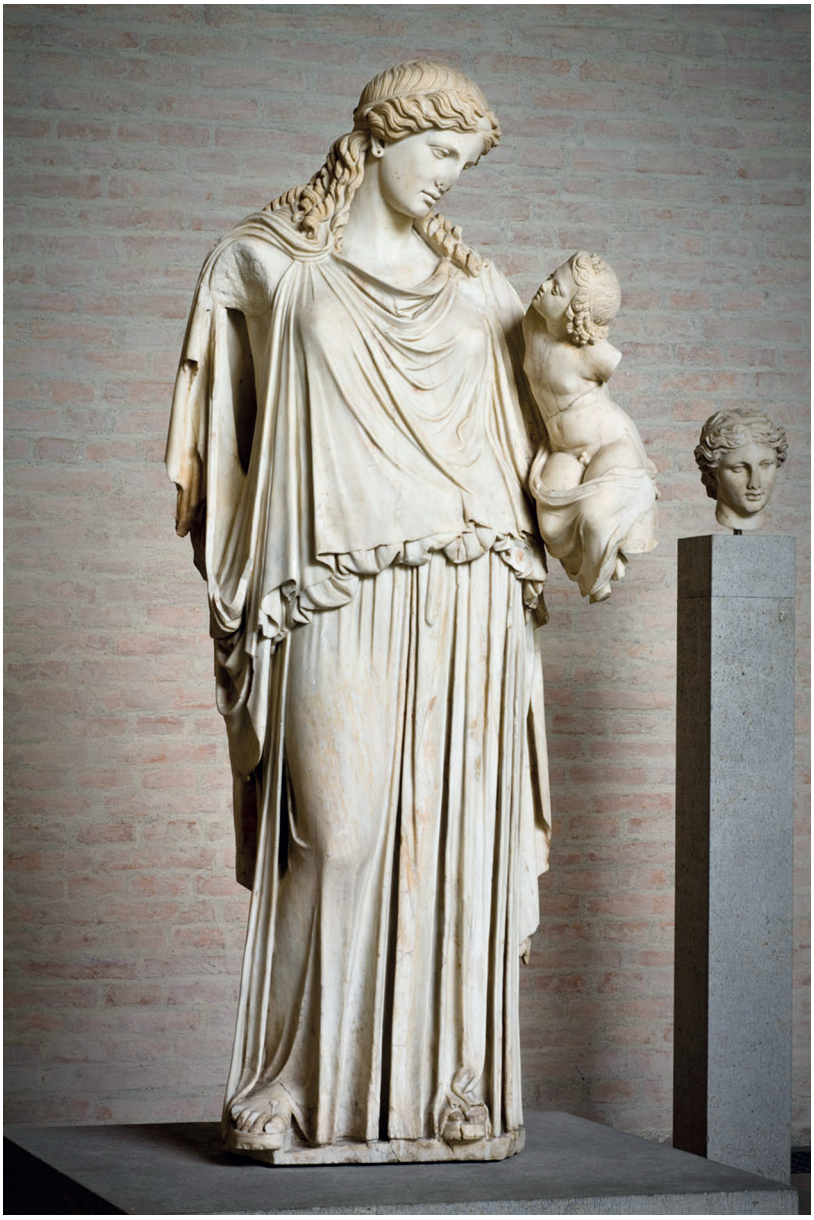

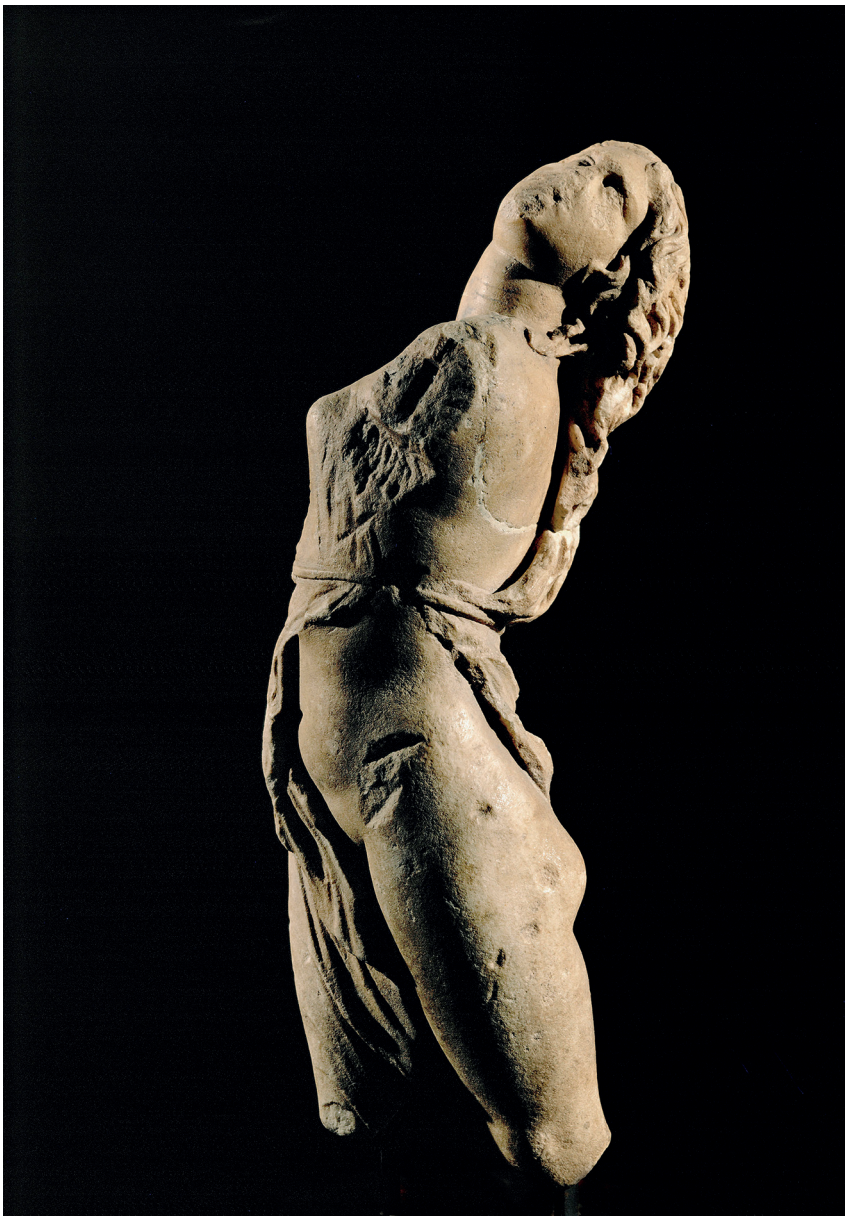

Study the photographs and answer the questions.

Statue A

Eirene and Ploutos

© OCR 2015

Statue B

Raging Maenad

(a) How typical are **Statue A** and **Statue B** of free-standing sculpture in the 4th century? **[25]**

(b) How far do you think that sculptors depicted gods and goddesses as more human than divine in the 4th century? **[25]**

Do **not** answer this question if you have already answered Question 1.

Marks are awarded for the quality of written communication in your answer.

2

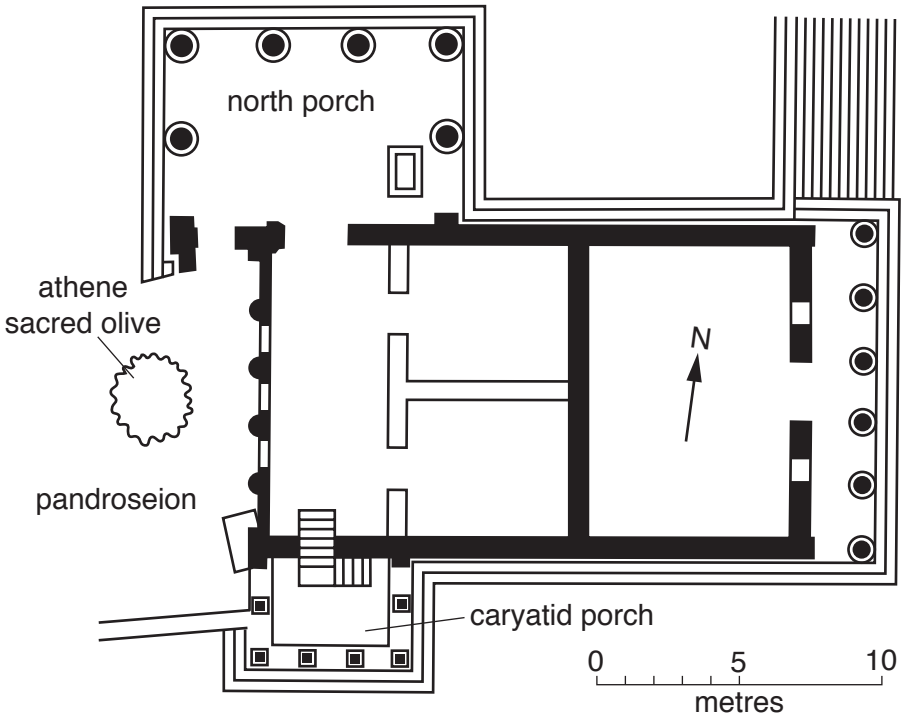

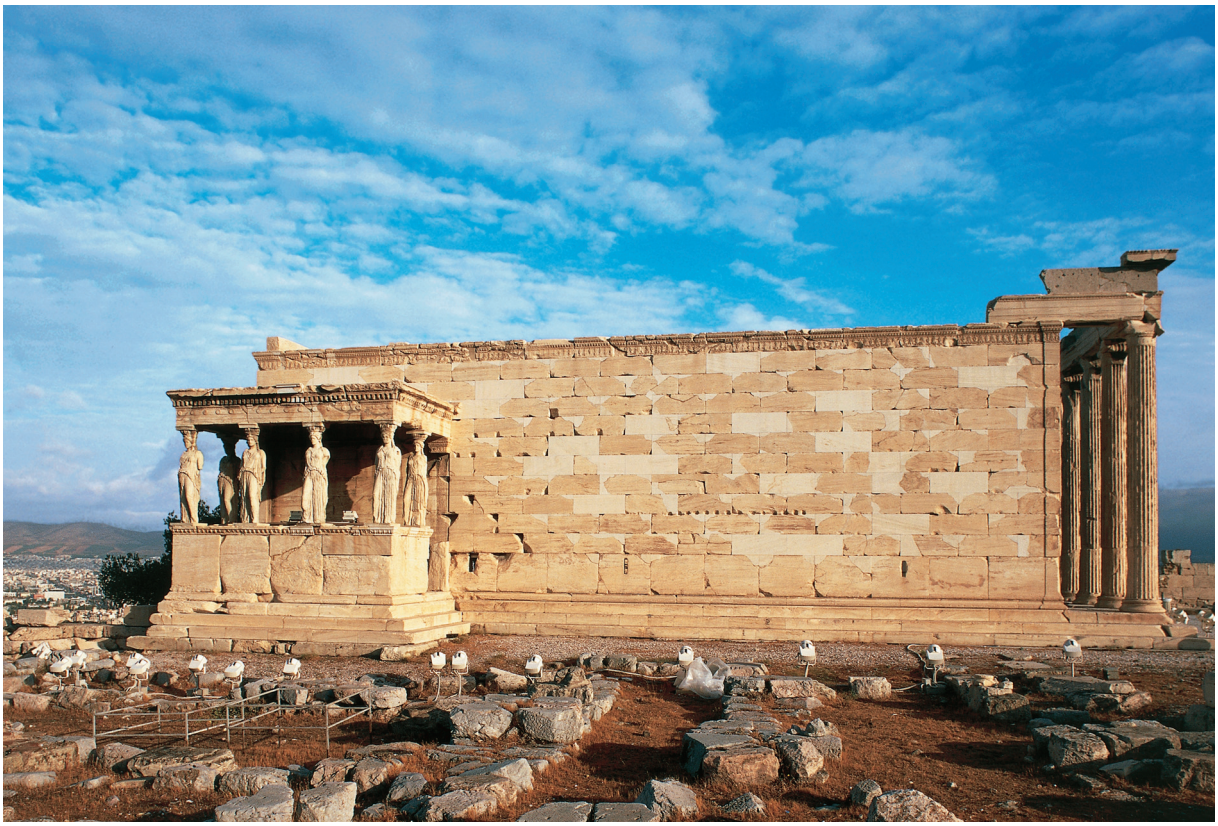

Study the illustrations and answer the questions.

Illustrations of the Erechtheion on the Acropolis at Athens

(a) With reference to the illustrations above, explain how successfully the architect overcame the problems he faced when designing the Erechtheion. **[25]**

(b) 'The temple was the main focus of worship in a sanctuary.' How far would you agree with this statement? In your answer, you should refer to **at least two** sanctuaries. **[25]**

[Section A Total: 50]

SECTION B – Essays

Answer **one** question.

Start your answer on a new page.

Marks are awarded for the quality of written communication in your answer.

3 'In vase-painting, the second half of the 6th century was a period of bold exploration and lively experimentation.' How far is this statement supported by the pots you have studied? **[50]**

4 'The subject matter and the simplicity of design of Early Classical pediments make them far more appealing than any of the earlier or later pediments.' To what extent do you agree with this judgement? **[50]**

[Section B Total: 50]

END OF QUESTION PAPER

© OCR 2015

BLANK PAGE

OCR
Oxford Cambridge and RSA

Copyright Information

OCR is committed to seeking permission to reproduce all third-party content that it uses in its assessment materials. OCR has attempted to identify and contact all copyright holders whose work is used in this paper. To avoid the issue of disclosure of answer-related information to candidates, all copyright acknowledgements are reproduced in the OCR Copyright Acknowledgements Booklet. This is produced for each series of examinations and is freely available to download from our public website (www.ocr.org.uk) after the live examination series.

If OCR has unwittingly failed to correctly acknowledge or clear any third-party content in this assessment material, OCR will be happy to correct its mistake at the earliest possible opportunity.

For queries or further information please contact the Copyright Team, First Floor, 9 Hills Road, Cambridge CB2 1GE.

OCR is part of the Cambridge Assessment Group; Cambridge Assessment is the brand name of University of Cambridge Local Examinations Syndicate (UCLES), which is itself a department of the University of Cambridge.

© OCR 2015