OCR
RECOGNISING ACHIEVEMENT

Wednesday 13 June 2012 – Afternoon

A2 GCE GEOGRAPHY

F763/I/2 Global Issues

INSERT 2 – RESOURCE BOOKLET

Duration: 2 hours 30 minutes

F7217906 12

INFORMATION FOR CANDIDATES

- This document consists of **10** pages. Any blank pages are indicated.

INSTRUCTION TO EXAMS OFFICER / INVIGILATOR

- Do not send this Insert for marking; it should be retained in the centre or recycled. Please contact OCR Copyright should you wish to re-use this document.

© OCR 2012 [L/500/8458]
DC (NH/SW) 44559/5

OCR is an exempt Charity

Earth hazards

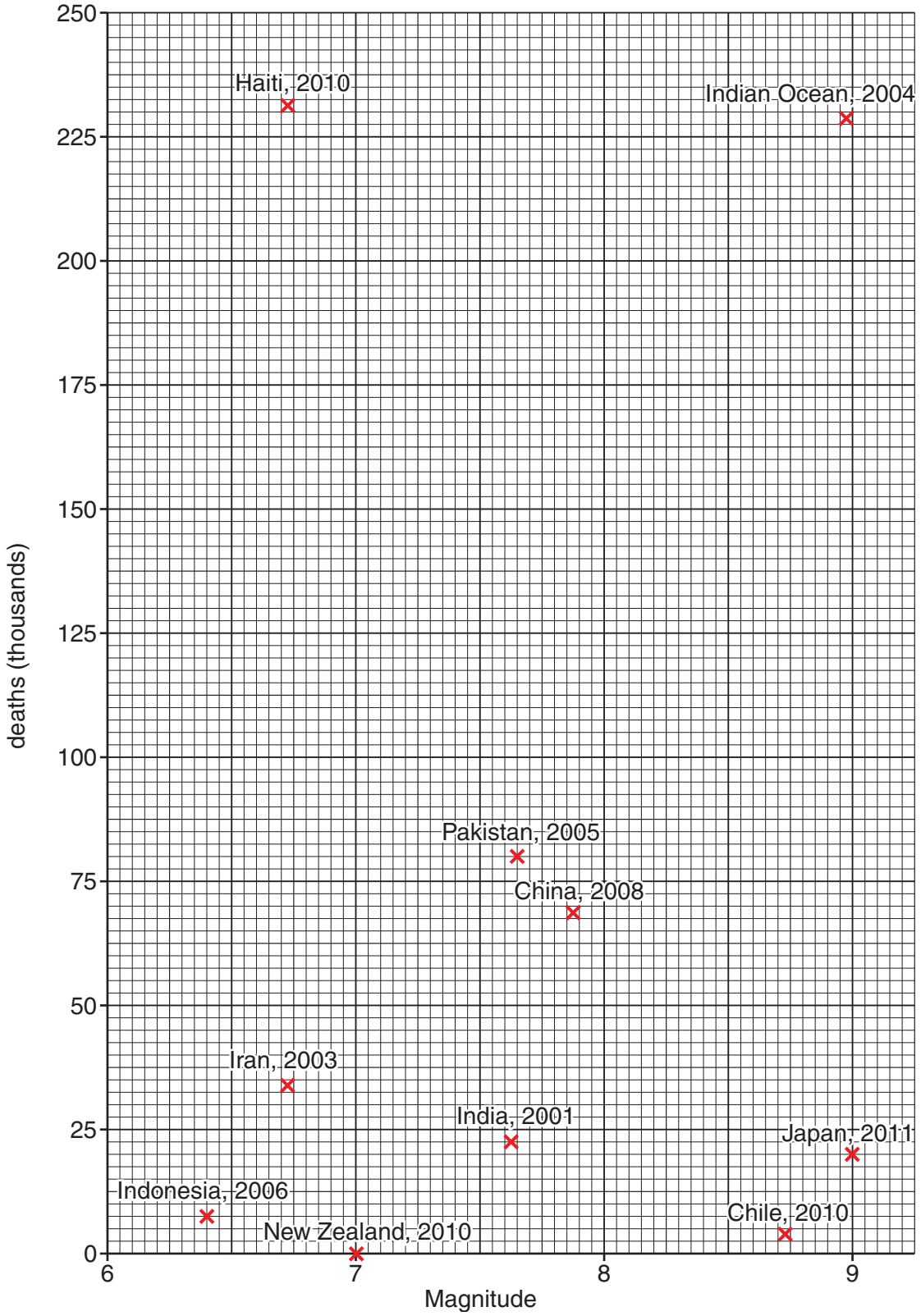

Fig. 1

Earthquake magnitude and deaths for selected events since 2001

Ecosystems and environments under threat

Fig. 2

An extract from a 2010 newspaper article about exploitation of a natural resource

Decline in fish stocks even worse than predicted

The UK's modern fishing fleet must work harder for the same catch as their sail-powered Victorian counterparts. In England and Wales, 19th century fishermen were landing four times as much as today. In 1937, at the peak of the UK's fishing industry, the catch was 14 times what it is now, said a study by the University of York and the Marine Conservation Society. The results, say researchers, indicate that technological developments and the exploitation of new fishing grounds have served to mask the decline of fish in British waters. The availability of certain bottom-living fish [like halibut, turbot, haddock and plaice] has dropped by 94% since the late 1930s.

Climatic hazards

Fig. 3

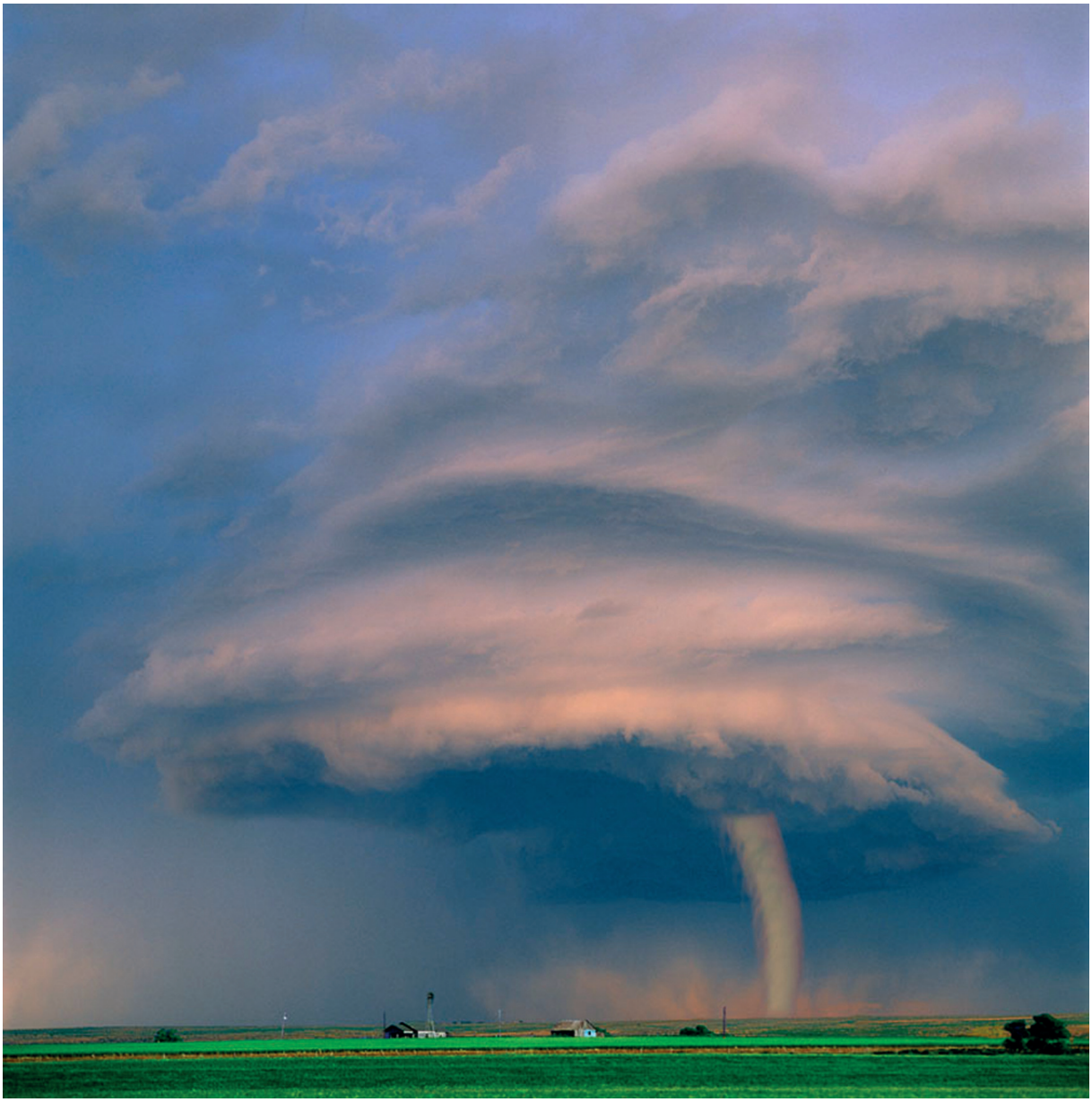

A photograph of a tornado

© OCR 2012

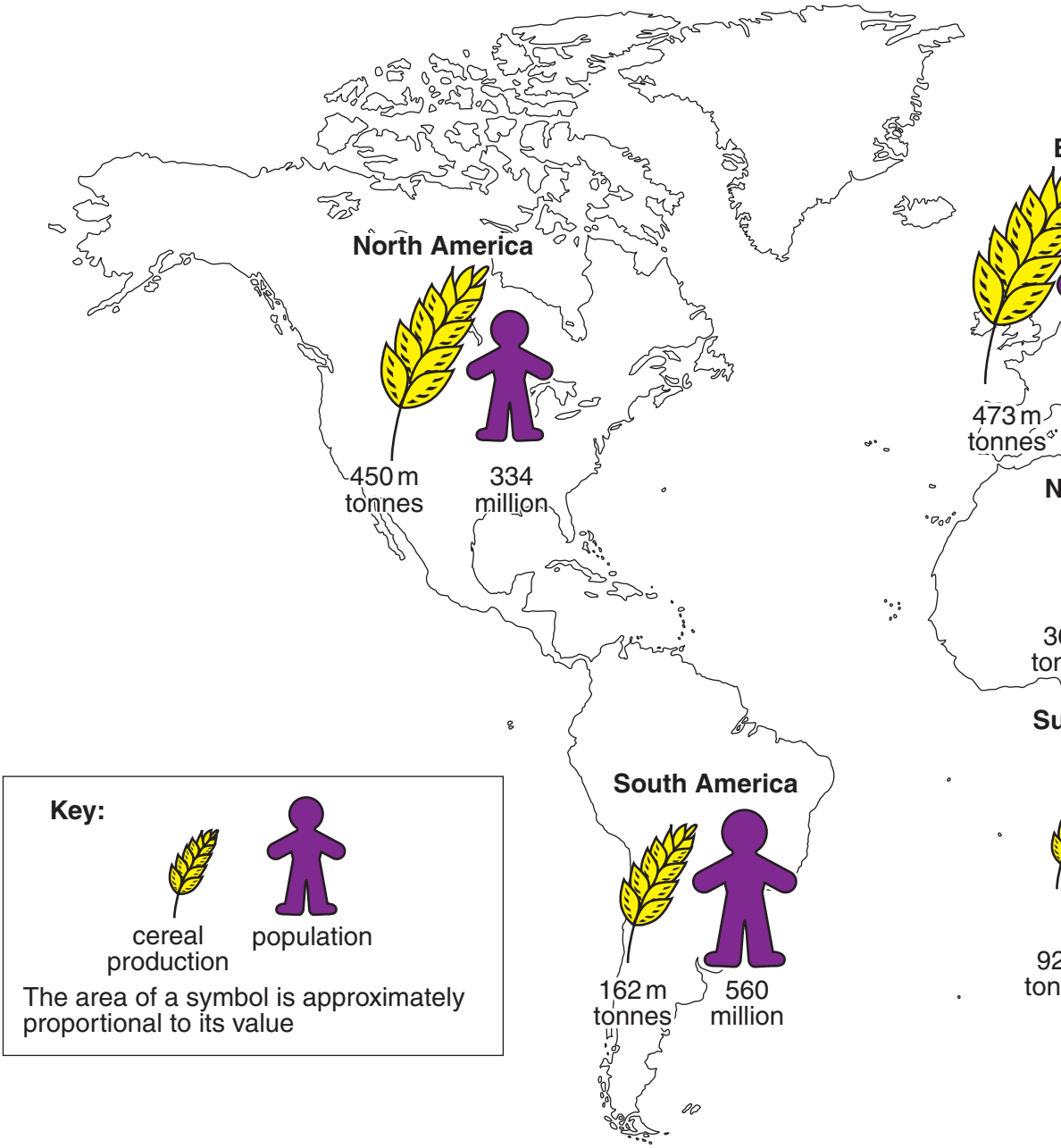

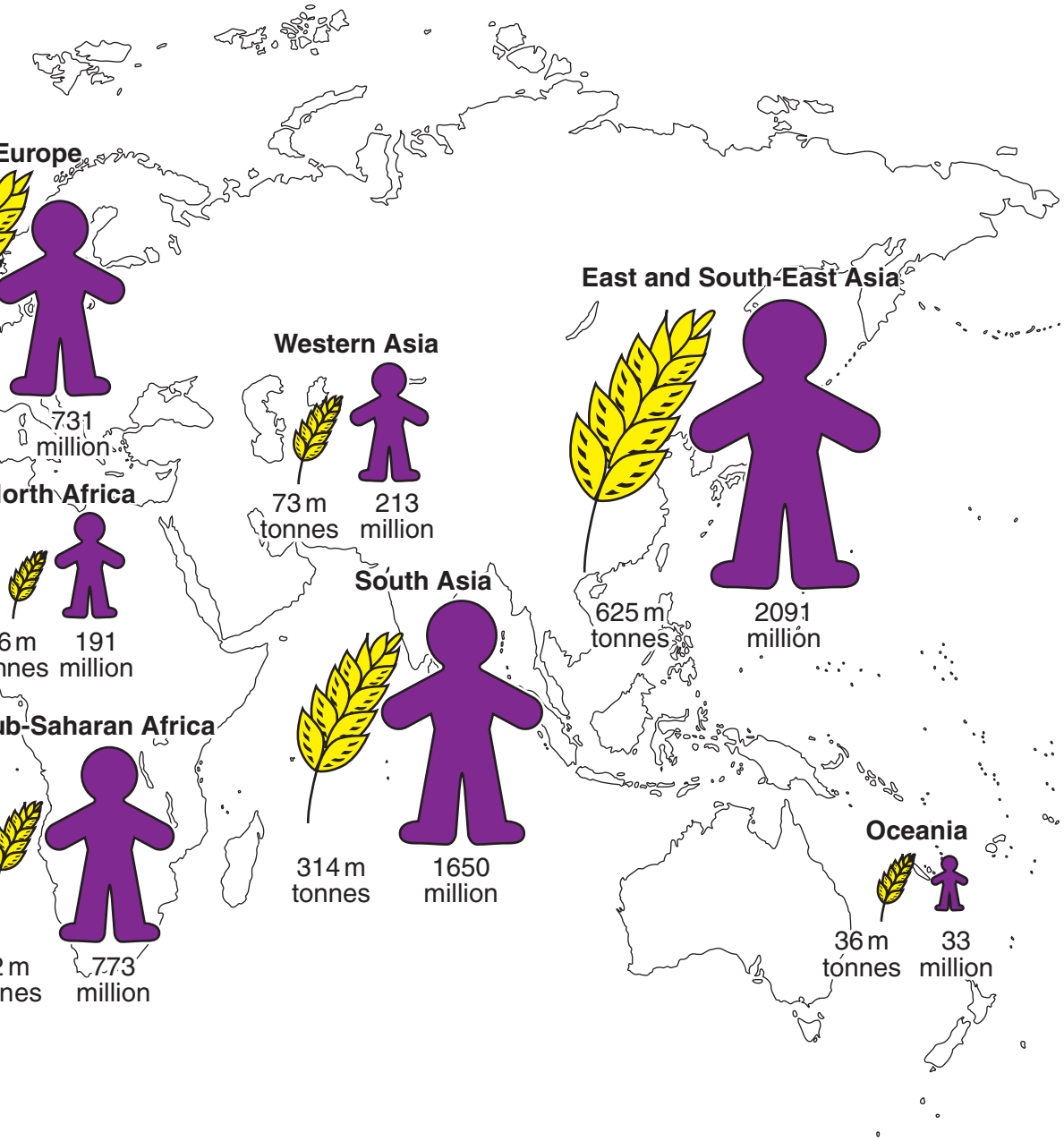

Population a

Fig

Total population and cereal produ

nd resources

g. 4

ction in major world regions, 2009

BLANK PAGE

FOLD OUT THIS PAGE
FOR FIG. 4

© OCR 2012

Globalisation

Fig. 5

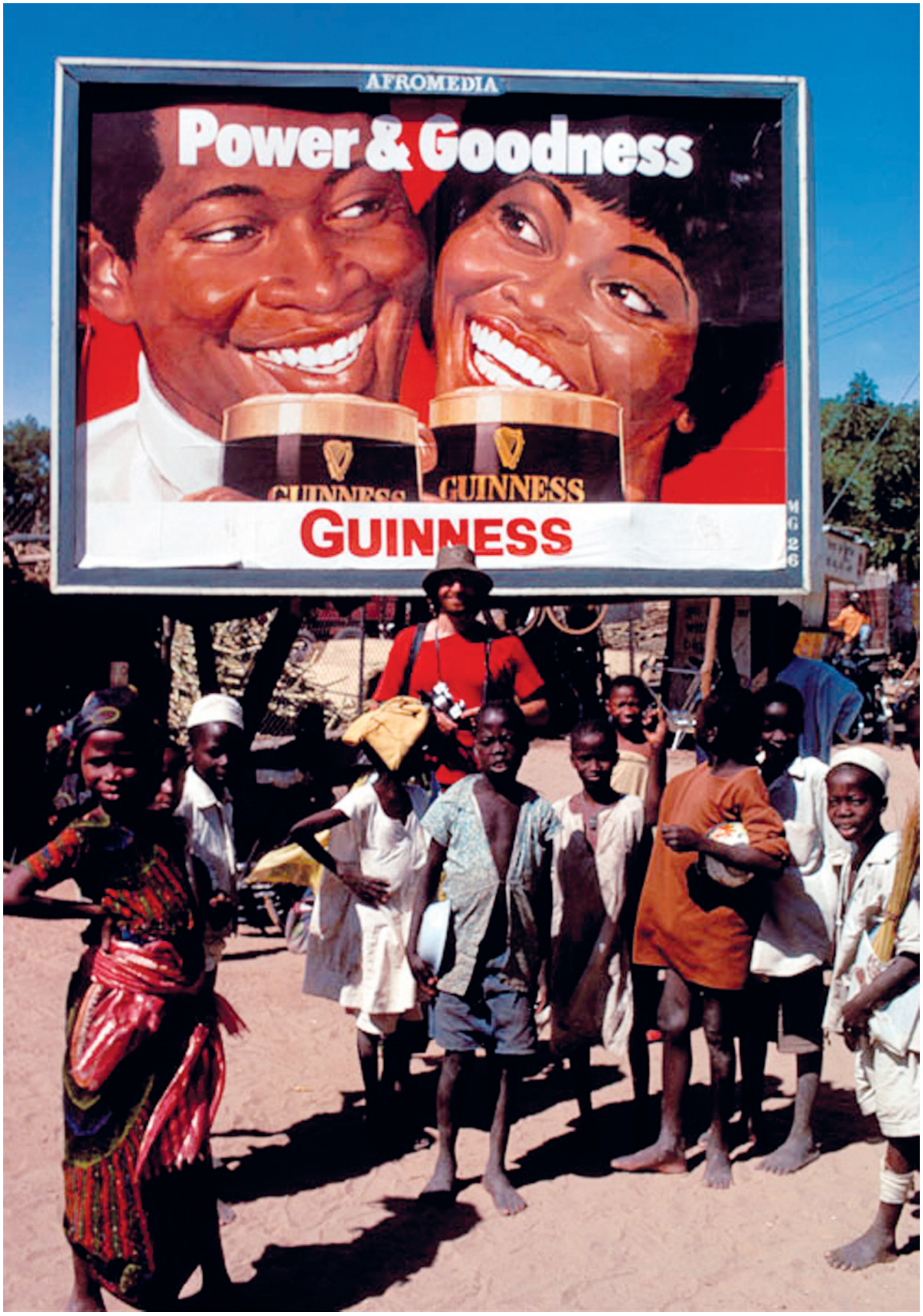

A photograph of an advertising billboard in Nigeria

Development and inequalities

Fig. 6

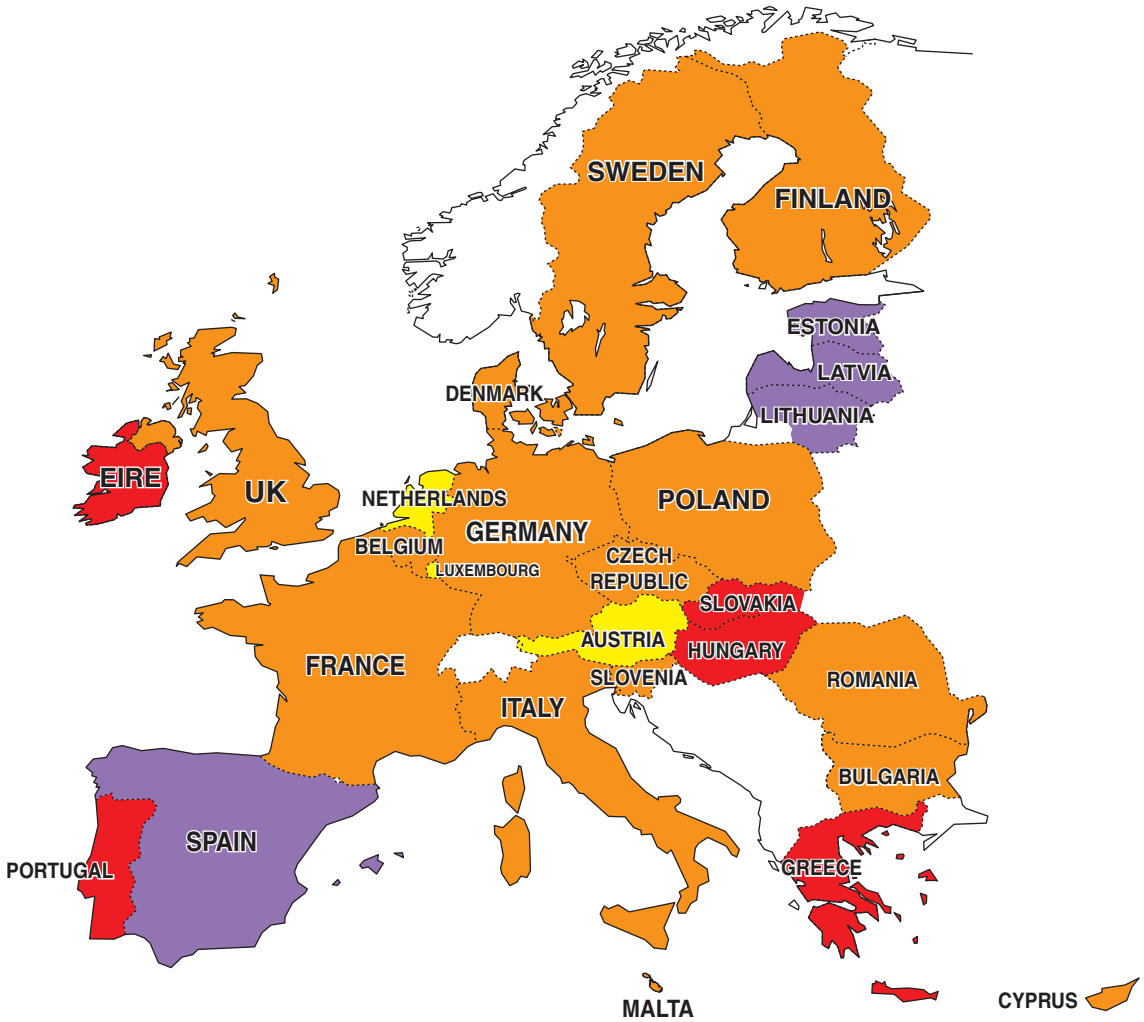

National percentage unemployment rates within the EU, 2010

Key:

- 15.1 – 20.0
- 10.1 – 15.0
- 5.1 – 10.0
- ≤ 5.0

Figures are unemployed persons aged 15 – 65 as a percentage of total labour force

© OCR 2012

RECOGNISING ACHIEVEMENT

Copyright Information

OCR is committed to seeking permission to reproduce all third-party content that it uses in its assessment materials. OCR has attempted to identify and contact all copyright holders whose work is used in this paper. To avoid the issue of disclosure of answer-related information to candidates, all copyright acknowledgements are reproduced in the OCR Copyright Acknowledgements Booklet. This is produced for each series of examinations and is freely available to download from our public website (www.ocr.org.uk) after the live examination series.

If OCR has unwittingly failed to correctly acknowledge or clear any third-party content in this assessment material, OCR will be happy to correct its mistake at the earliest possible opportunity.

For queries or further information please contact the Copyright Team, First Floor, 9 Hills Road, Cambridge CB2 1GE.

OCR is part of the Cambridge Assessment Group; Cambridge Assessment is the brand name of University of Cambridge Local Examinations Syndicate (UCLES), which is itself a department of the University of Cambridge.

© OCR 2012