UNIVERSITY OF CAMBRIDGE INTERNATIONAL EXAMINATIONS
General Certificate of Education Advanced Subsidiary Level and Advanced Level

GEOGRAPHY **9696/22**

Paper 2 Advanced Physical Options **May/June 2011**

INSERT

1 hour 30 minutes

READ THESE INSTRUCTIONS FIRST

This Insert contains all the Figures referred to in the questions.

This document consists of **4** printed pages.

© UCLES 2011

UNIVERSITY of CAMBRIDGE
International Examinations

www.XtremePapers.net

Fig. 1 for Question 1

Tropical latosol

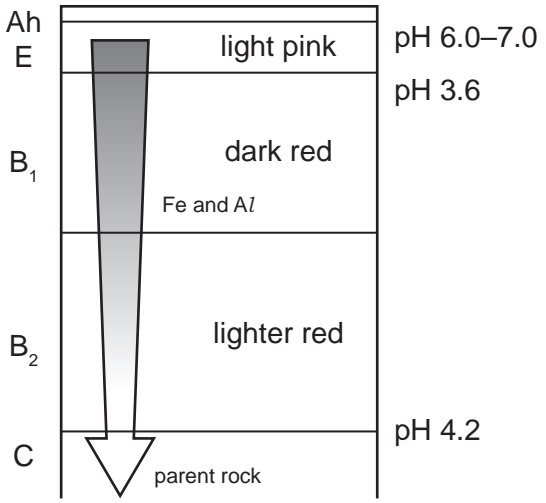

Fig. 2 for Question 3

Some coastal landforms

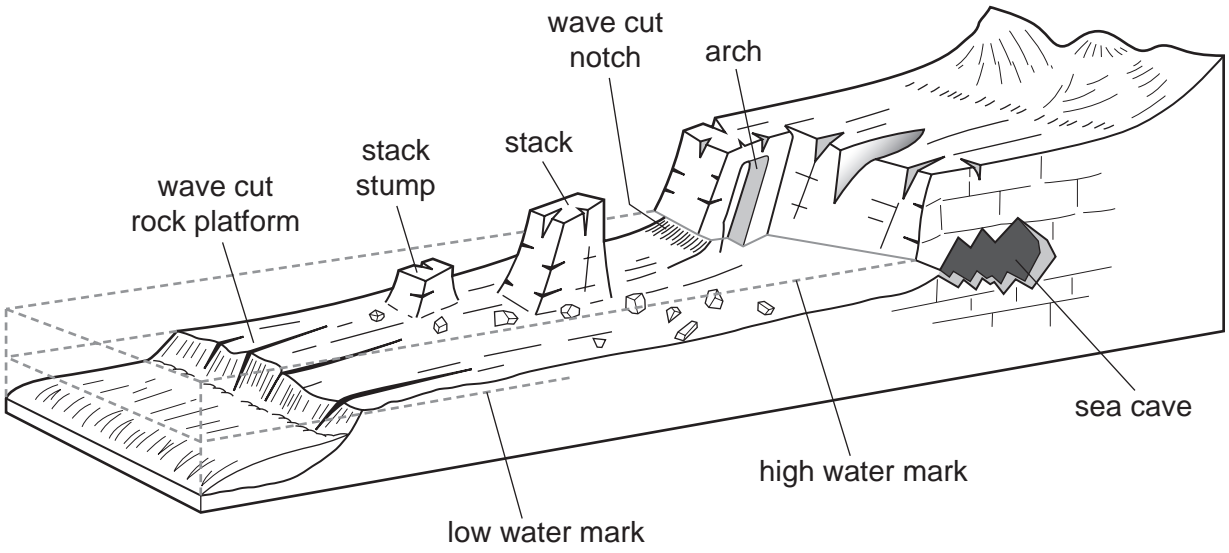

© UCLES 2011

www.XtremePapers.net

Fig. 3 for Question 5

Location and magnitude of earthquakes

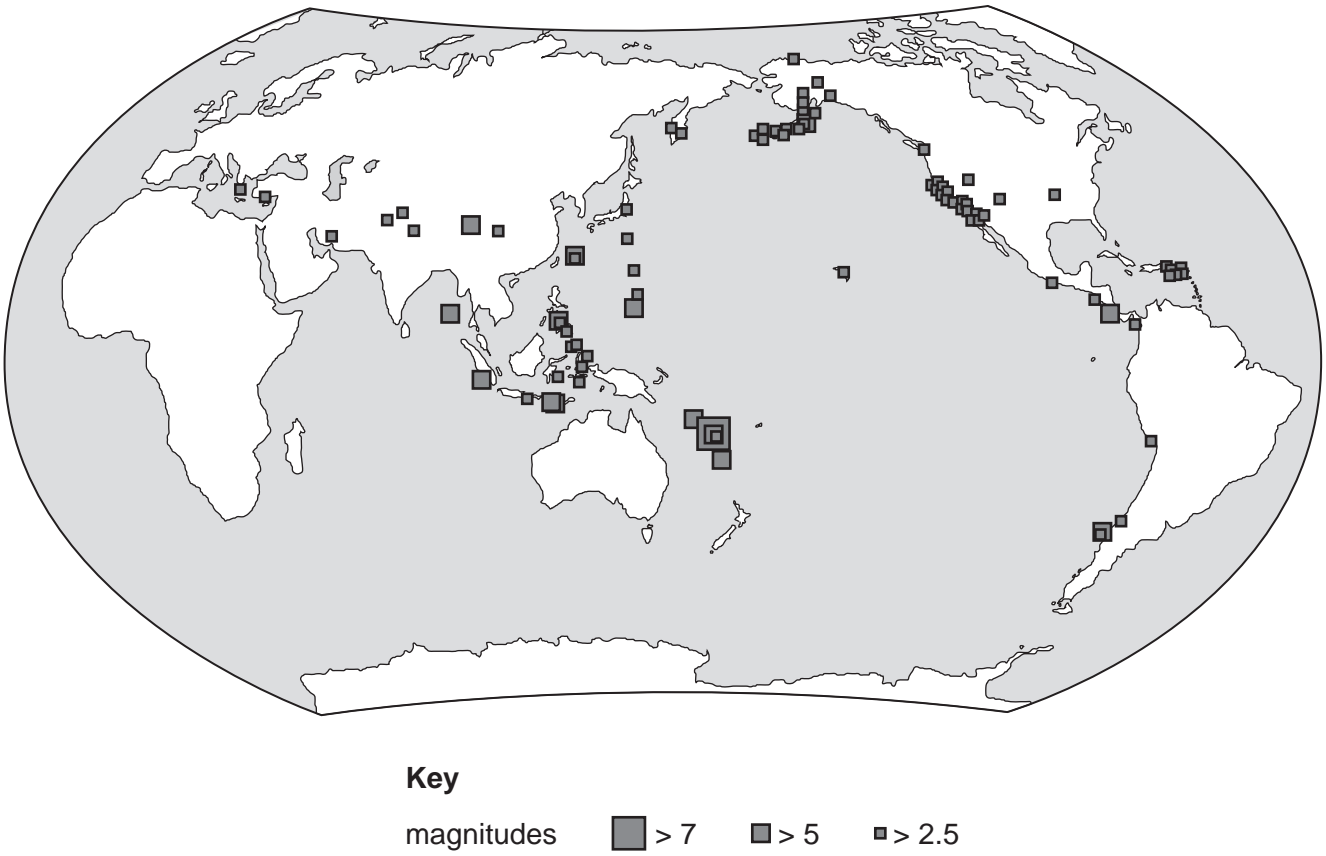

www.XtremePapers.net

Fig. 4 for Question 7

Some types of sand dune

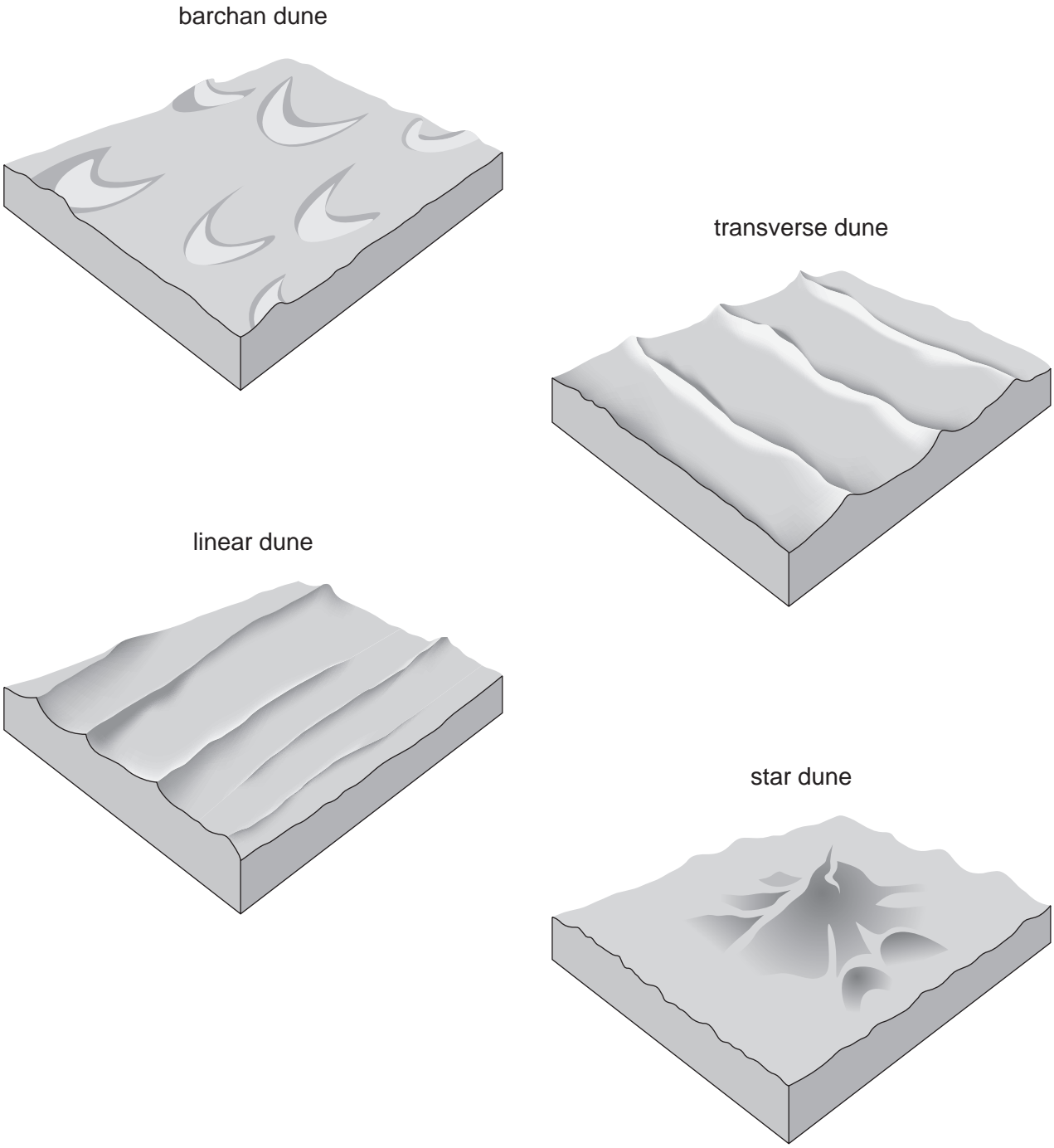

Permission to reproduce items where third-party owned material protected by copyright is included has been sought and cleared where possible. Every reasonable effort has been made by the publisher (UCLES) to trace copyright holders, but if any items requiring clearance have unwittingly been included, the publisher will be pleased to make amends at the earliest possible opportunity.

University of Cambridge International Examinations is part of the Cambridge Assessment Group. Cambridge Assessment is the brand name of University of Cambridge Local Examinations Syndicate (UCLES), which is itself a department of the University of Cambridge.

© UCLES 2011

www.XtremePapers.net