UNIVERSITY OF CAMBRIDGE INTERNATIONAL EXAMINATIONS
General Certificate of Education Advanced Subsidiary Level and Advanced Level

**GEOGRAPHY** **9696/22**

Paper 2 Advanced Physical Options **May/June 2010**

INSERT

**1 hour 30 minutes**

**READ THESE INSTRUCTIONS FIRST**

This Insert contains all the Figures referred to in the questions.

This document consists of **4** printed pages.

IB10 06_9696_22_INSERT/2RP
© UCLES 2010

UNIVERSITY of CAMBRIDGE
International Examinations



WWW.XTREMEPAPERS.NET

**Figs 1A and 1B for Question 1**

**Weathering in a tropical environment**

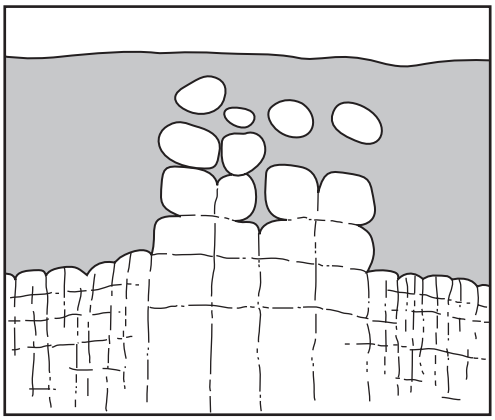

**Fig. 1A**

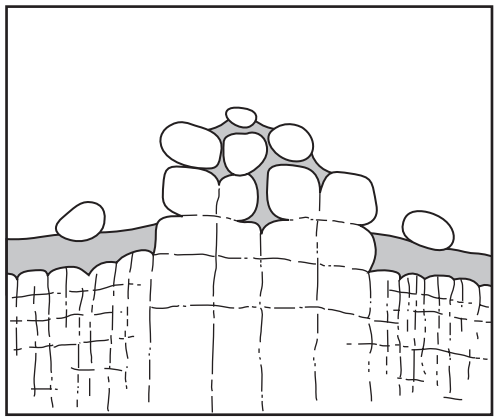

**Fig. 1B**

**Fig. 2 for Question 3**

**Stages in the formation of coral reefs**

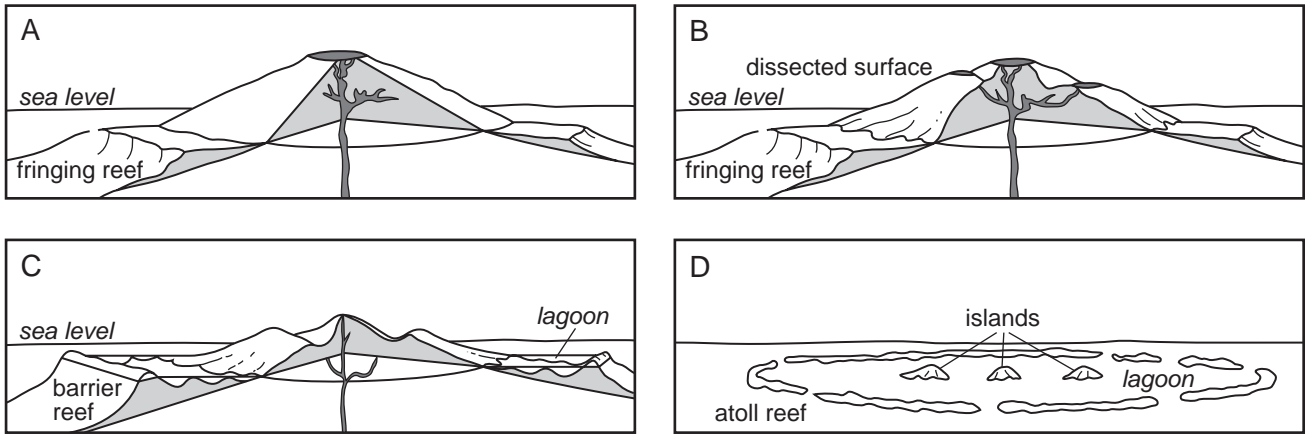


© UCLES 2010

WWW.XTREMEPAPERS.NET

**Figs 3A and 3B for Question 5**

**Two types of snow avalanche**

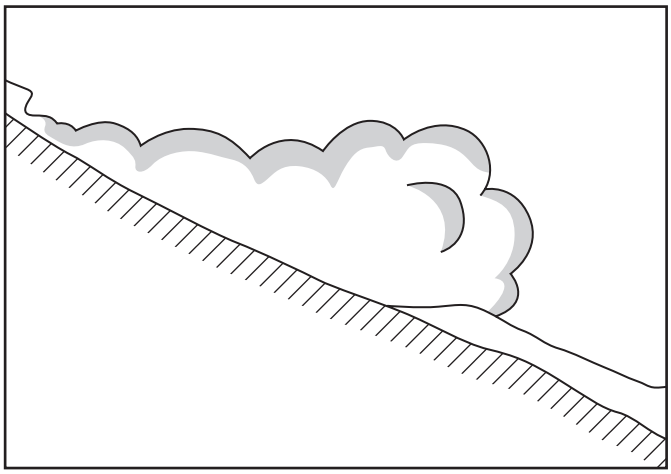

**Fig. 3A**

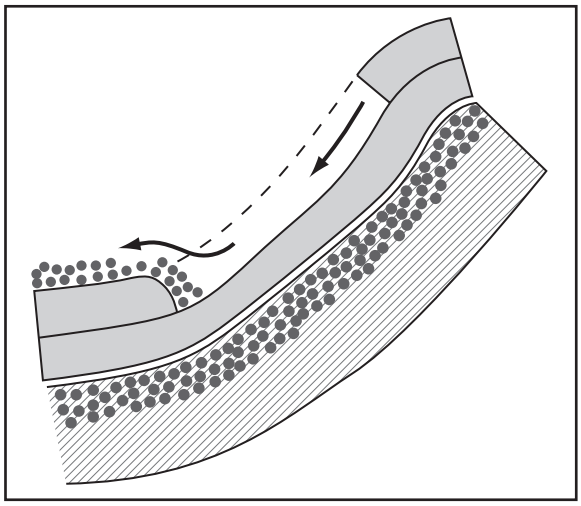

**Fig. 3B**

© UCLES 2010


WWW.XTREMEPAPERS.NET

**Fig. 4 for Question 7**

**Areas at high risk from desertification**

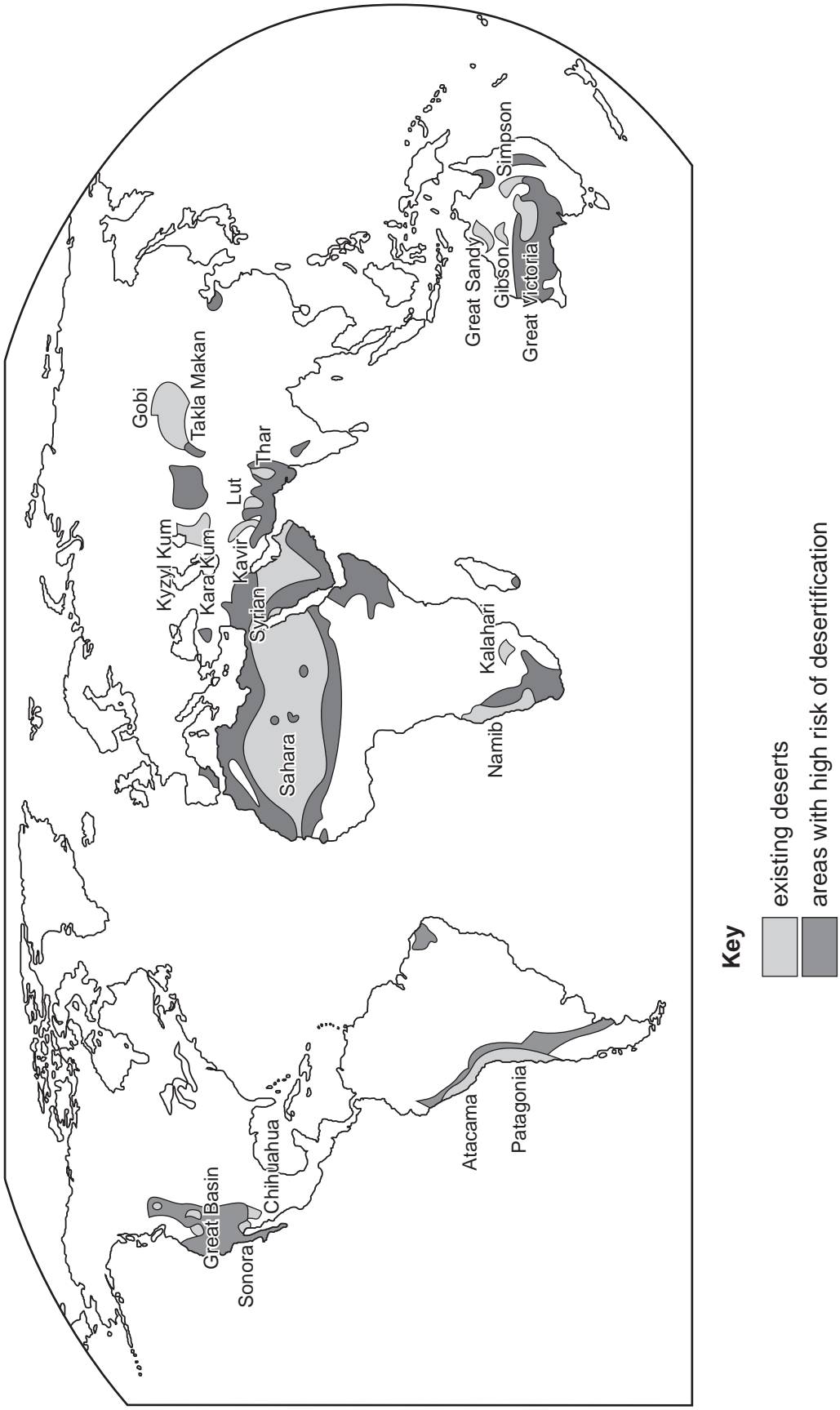


Permission to reproduce items where third-party owned material protected by copyright is included has been sought and cleared where possible. Every reasonable effort has been made by the publisher (UCLES) to trace copyright holders, but if any items requiring clearance have unwittingly been included, the publisher will be pleased to make amends at the earliest possible opportunity.

University of Cambridge International Examinations is part of the Cambridge Assessment Group. Cambridge Assessment is the brand name of University of Cambridge Local Examinations Syndicate (UCLES), which is itself a department of the University of Cambridge.

© UCLES 2010



WWW.XTREMEPAPERS.NET